Week 4: Maths Quiz Shape Codes Answers 04 05 20

For each puzzle work out what each shape is worth by solving the calculations. The codes get more difficult!

Code 1

		ten
		eight
six	twelve	eighteen

Code 3

			14
			12
			10
10	18	8	36

Code 2

		10
		15
		12
15	22	37

Code 4

				21
				30
				15
21	12	19	14	66