Week 4: Maths Puzzles Shape Codes 04 05 20

Fill each grid by working out what each shape is worth using the completed calculations. The codes get more difficult!

Code 1

		ten
		eight
six		

Code 3 Here is a clue to start you off = 4

			14
	18		

Code 2

		10
		15
		12

Code 4

				30
21		19	14	
